Combinations That Equal 1

Use these rectangles to find combinations of fractions that equal 1. Show the fractions on each rectangle and write the matching equation underneath.

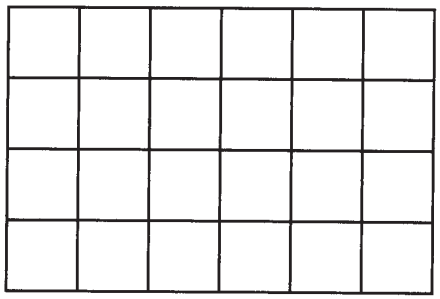

_____ = 1

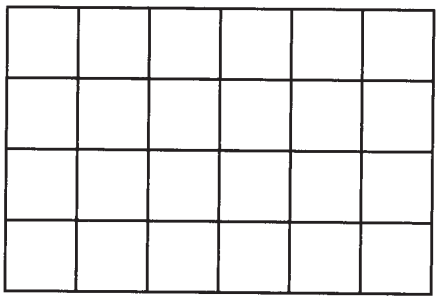

_____ = 1

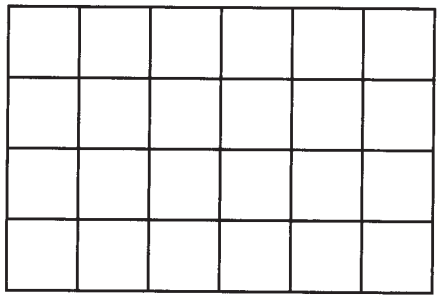

_____ = 1

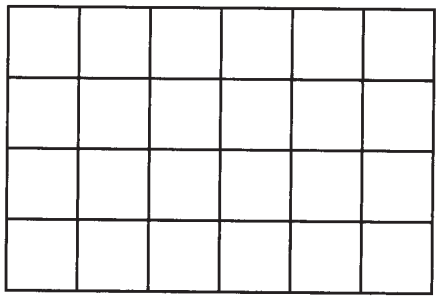

_____ = 1

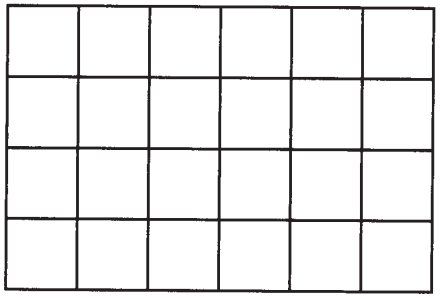

_____ = 1

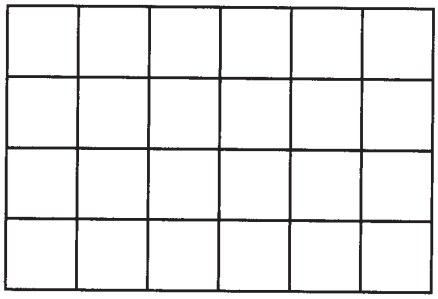

_____ = 1

© Pearson Education 4